Maths Puzzler

November 2018

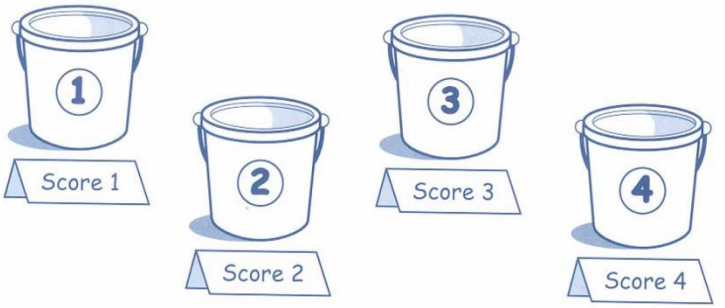

Dan threw 3 bean-bags.
Each bag went in a bucket.
More than one bag can go in a bucket.

1. What is the highest score Dan can get?
2. Find three ways to score 6.
3. Find three ways to score 9.
4. What other scores can Dan get?

Monthly Maths Stars!

Y1- Elsa Williams - For super effort with all maths learning!

Y2- Ben Mitchell -For fantastic enthusiasm for maths!

Congratulations!

Cool maths APP's to try ...

Sumo maths
Cloud tables
Squeebles
Number monster
Math Bingo
Mr Thorne's Addition Space station
Monster Math

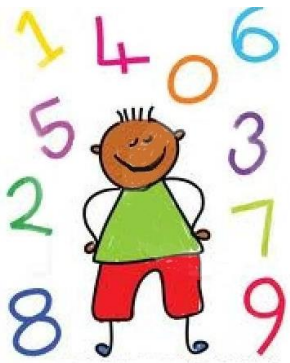

Space Monster Challenge

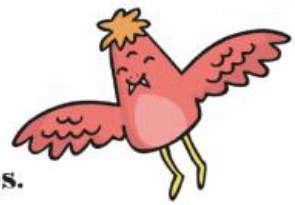

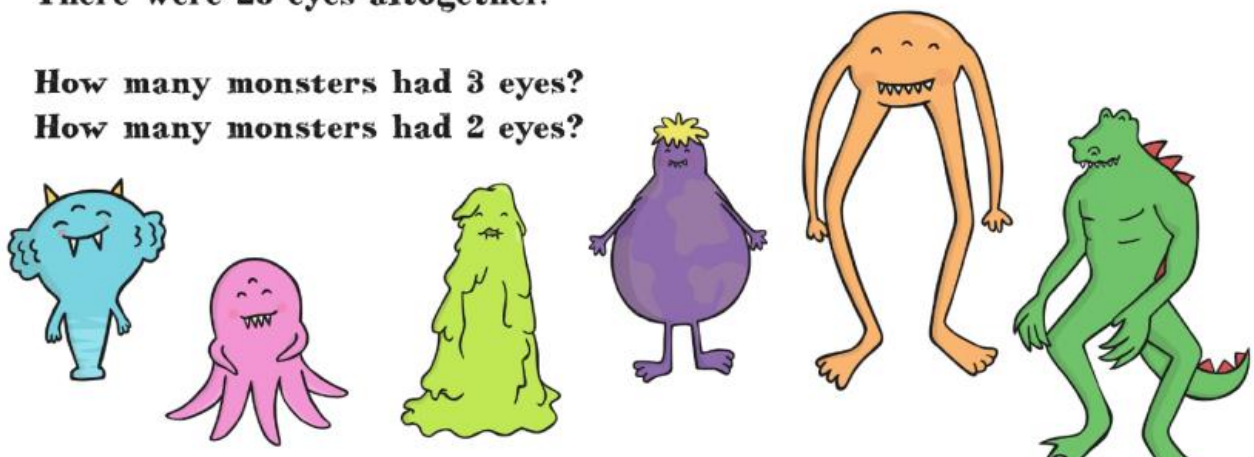

Space monsters have landed on our planet!

Some of the monsters have 2 eyes and some have 3 eyes.
There were 28 eyes altogether.

How many monsters had 3 eyes?
How many monsters had 2 eyes?

How many different answers can you find?.

Do you have a maths puzzle that you would like to share?

Have your chance to challenge your friends by dropping your idea to Miss Stainer and being published in next months 'Puzzler!'

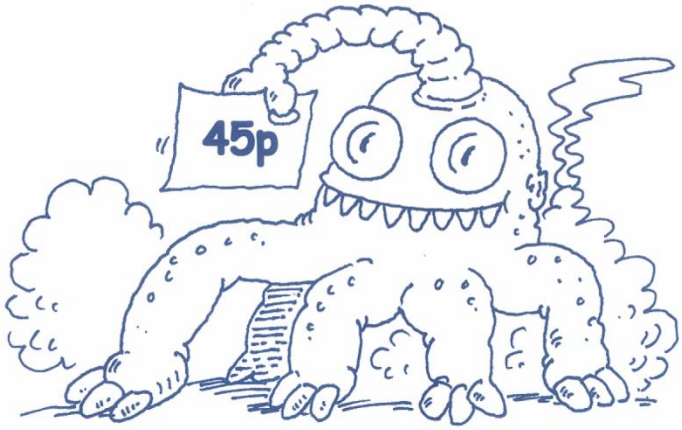

Alesha bought a monster using only silver coins. It cost her 45p.
There are nine different ways to pay 45p exactly using only silver coins.
Find as many as you can!

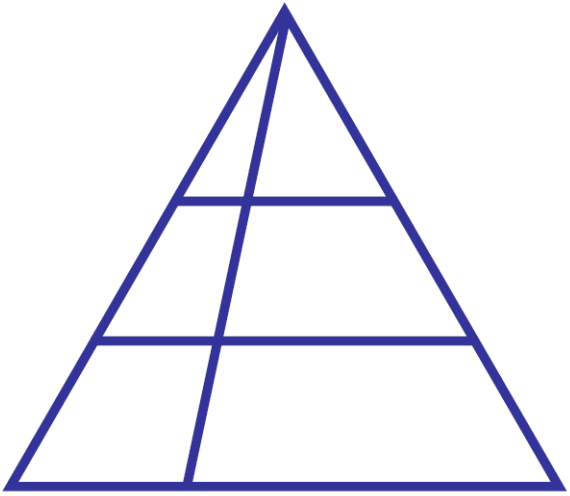

How many triangles can you count?

Draw your own diagram to count triangles.
How many can a friend find?
Can you find more?

Baking Challenge

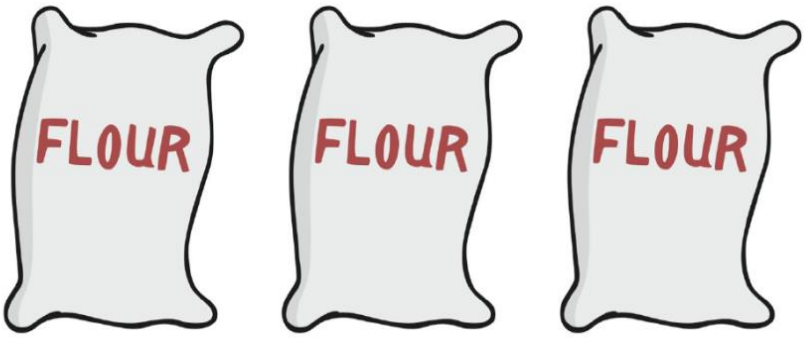

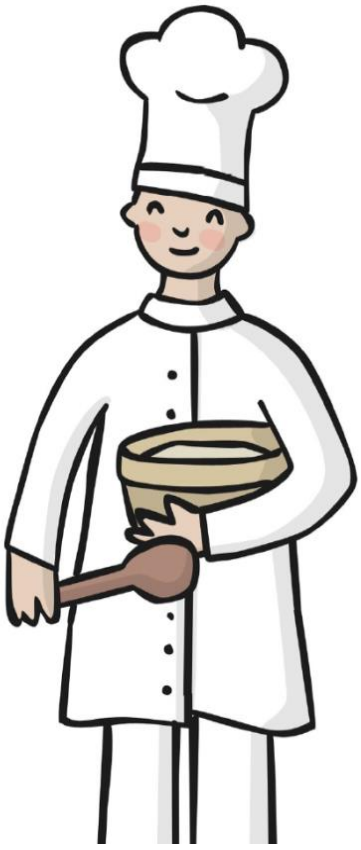

This baker has three bags of flour. Each is a different weight.

The first and third weigh 11kg altogether.
The first and second weigh 7kg altogether.
The second and third weigh 8kg altogether.

What is the weight of each bag of flour?